DROM NS

MATHS WEEK 14TH – 22ND OCTOBER

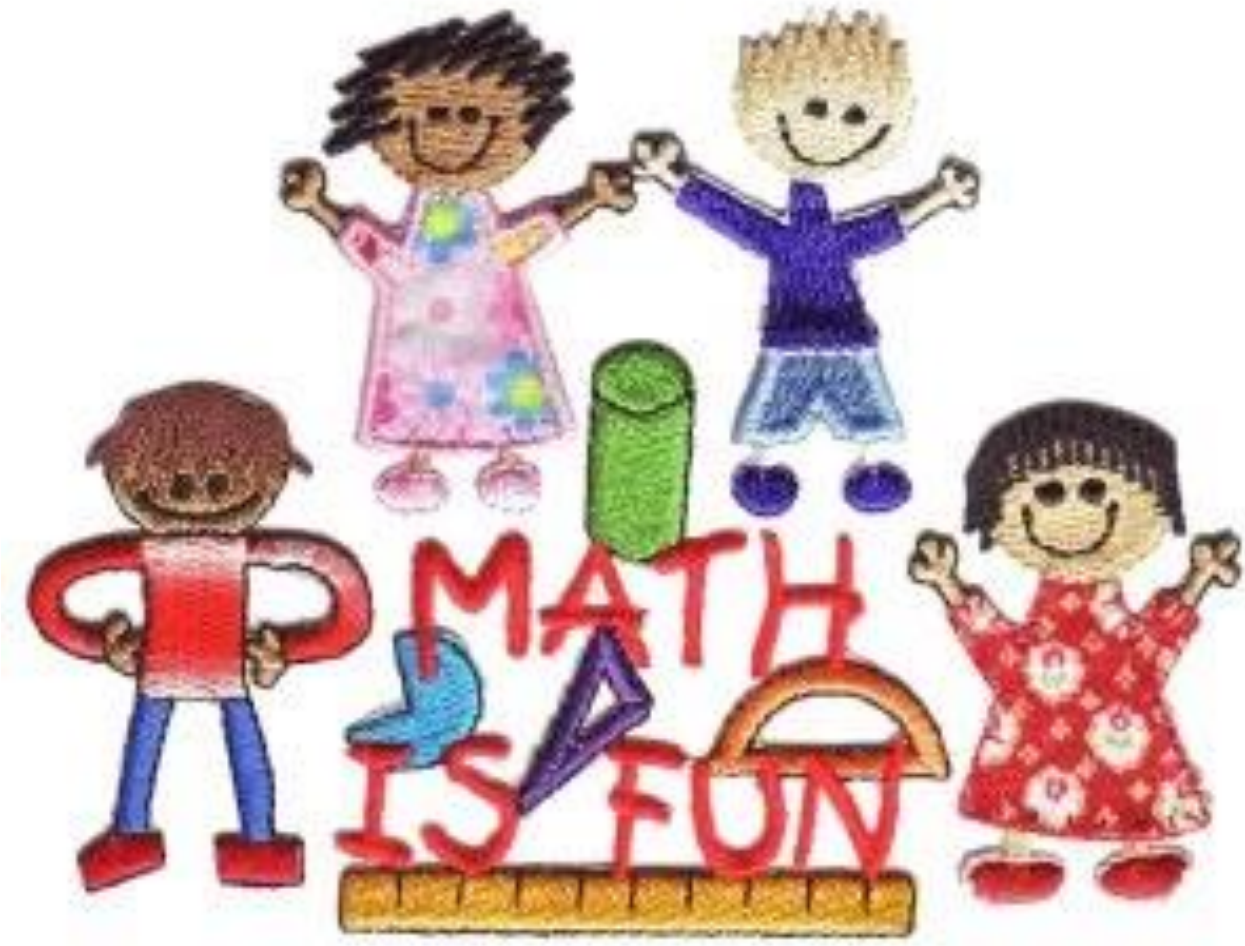

NAME: _____

CLASS: _____

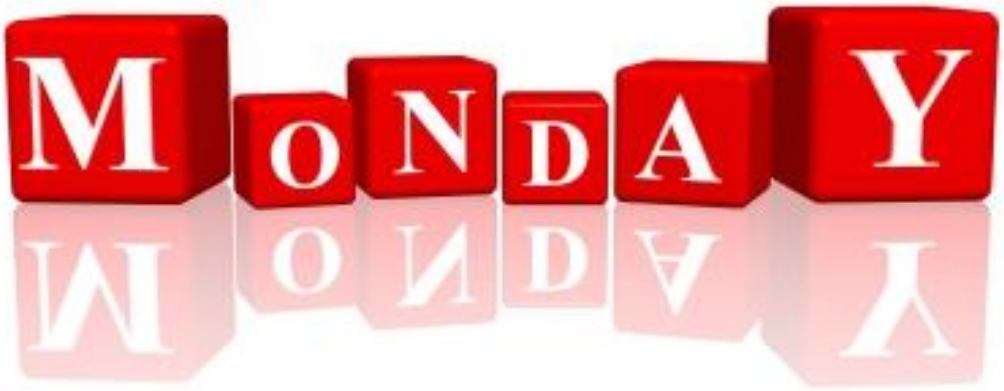

How many legs?

1. There are 7 girls on a bus.
2. Each girl has 7 backpacks.
3. In each backpack, there are 7 big cats.
4. For every big cat there are 7 little cats.

ANSWER: _____

Tuesday

A milkman has an 8-litre container full of milk, and also two empty containers that measure 5 litres and 3 litres. He needs to deliver 4 litres of milk to a customer.
The milkman has no other spare containers and no way to mark any containers. He does not want to pour milk away. How will he measure the 4 litres of milk?

ANSWER:

1. _____
2. _____
3. _____
4. _____
5. _____
6. _____

Wednesday

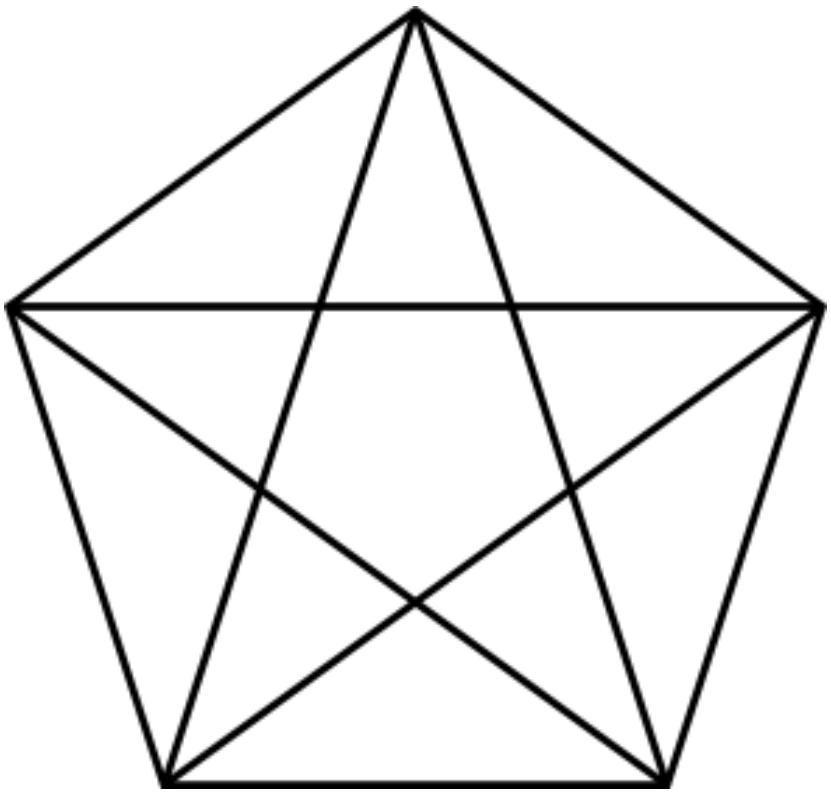

How many triangles?

Answer: _____

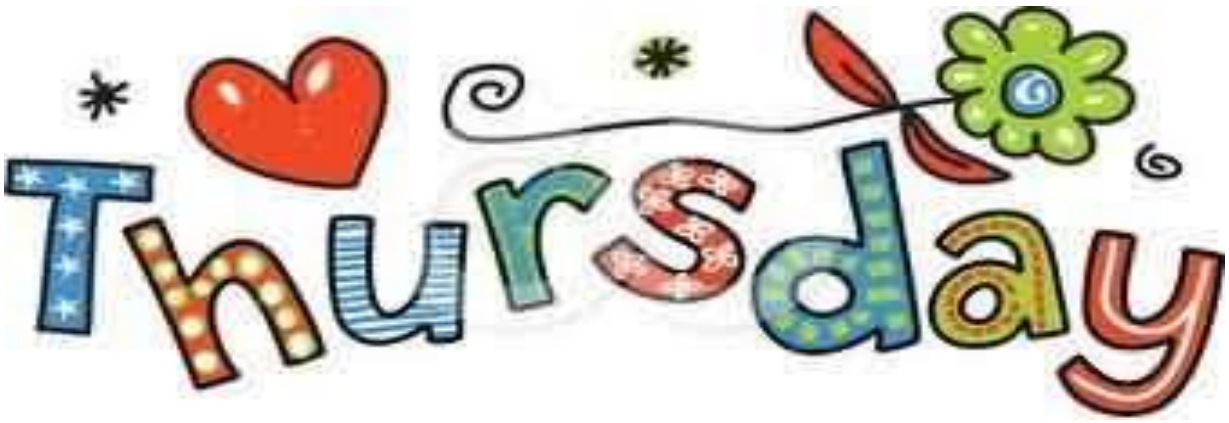

This pie chart shows favourite sports as voted for by one hundred people.

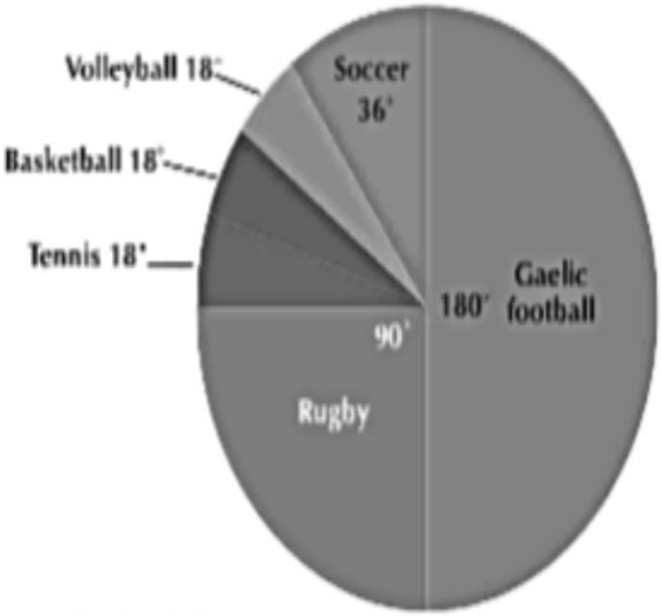

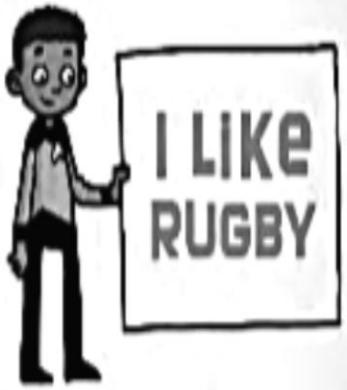

1. 50% prefer Gaelic football. True ☐ False ☐
2. $\frac{1}{4}$ prefer rugby. True ☐ False ☐
3. 5% prefer basketball. True ☐ False ☐
4. 4 people prefer either basketball or tennis. True ☐ False ☐

FRIDAY

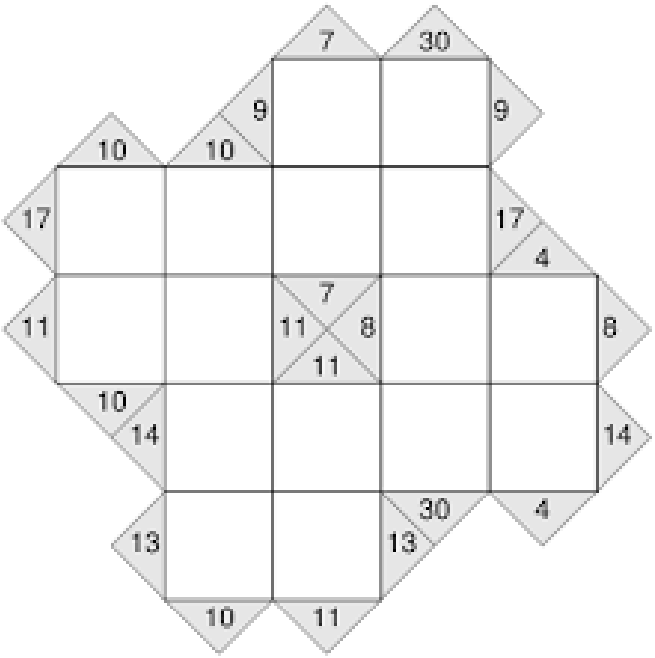

Kakuro puzzles are "cross-sum" puzzles—like mathematical crossword puzzles. Using the numbers 1 – 9, each "word" must add up to the number provided in the clue above it or to the left.